2nd Grade Common Core Math
Standard: 2.G.A.1

Name: _____

Shapes

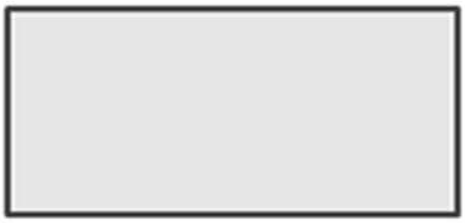

Give the name and properties of each shape:

# of Sides: _____

# of Vertices: _____

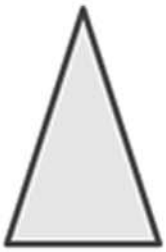

Name: _____

# of Sides: _____

# of Vertices: _____

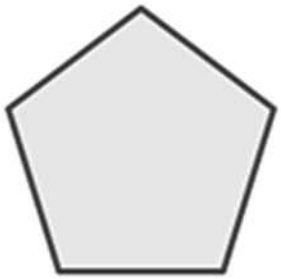

Name: _____

# of Sides: _____

# of Vertices: _____

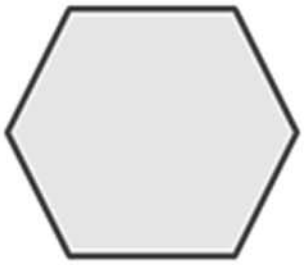

Name: _____

# of Sides: _____

# of Vertices: _____

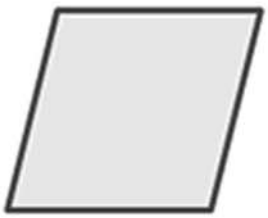

Name: _____

# of Sides: _____

# of Vertices: _____

Name: _____

EdThings.com